Hot text and clickable objects

Name: _____ **Date:** _____

1. Travis made a list of numbers to start at 25 and skip count by 5. What number should *not* be in the list?

   Mark the number.

   25, 30, 35, 40, 44, 50, 55

2.

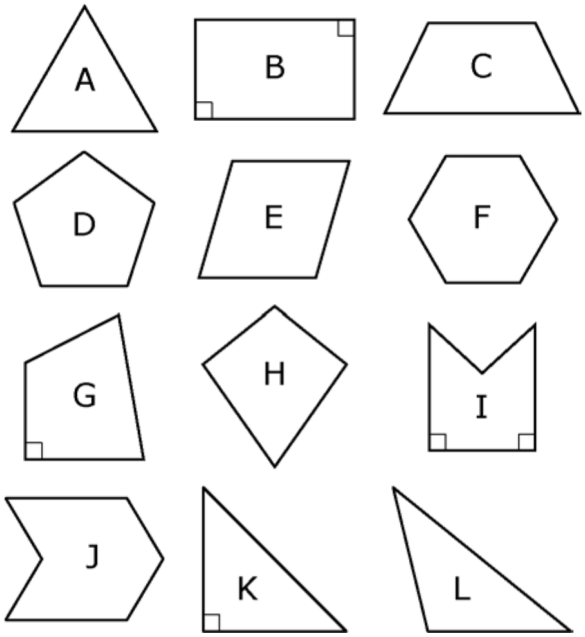

Use the figures below to answer the following question.

   Select all of the figures that do *not* have an obtuse angle.

3.

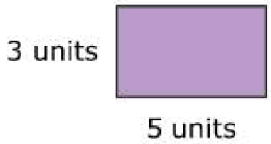

Tory compares the areas of different figures to the area of the purple rectangle.

Which figures have the same area as the purple rectangle?

Select the figures you want to choose.

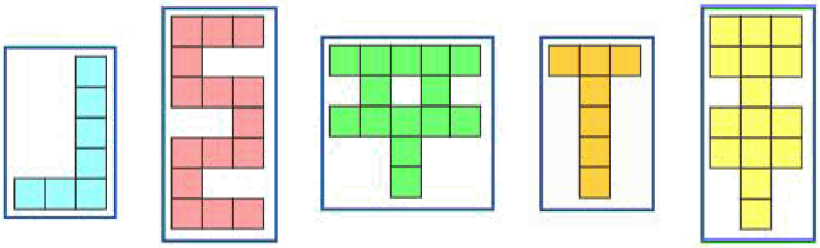

= 1 square unit

4.

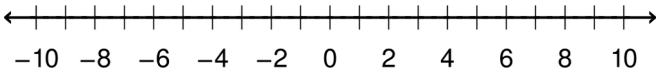

What are the solutions to the equation $x^2 = 64$?

Select all the correct answers on the number line.

5. Rashad is preparing his monthly budget for college. The table shows Rashad's budget.

Which categories represent more than 10% of the total budget?

Select *three* correct answers.

Rashad's Monthy Budget

Category	**Monthy Amount (dollars)**
Groceries	250
Gasoline	90
Cell Phone	100
Rent	440
Entertainment	110
Utilities	75